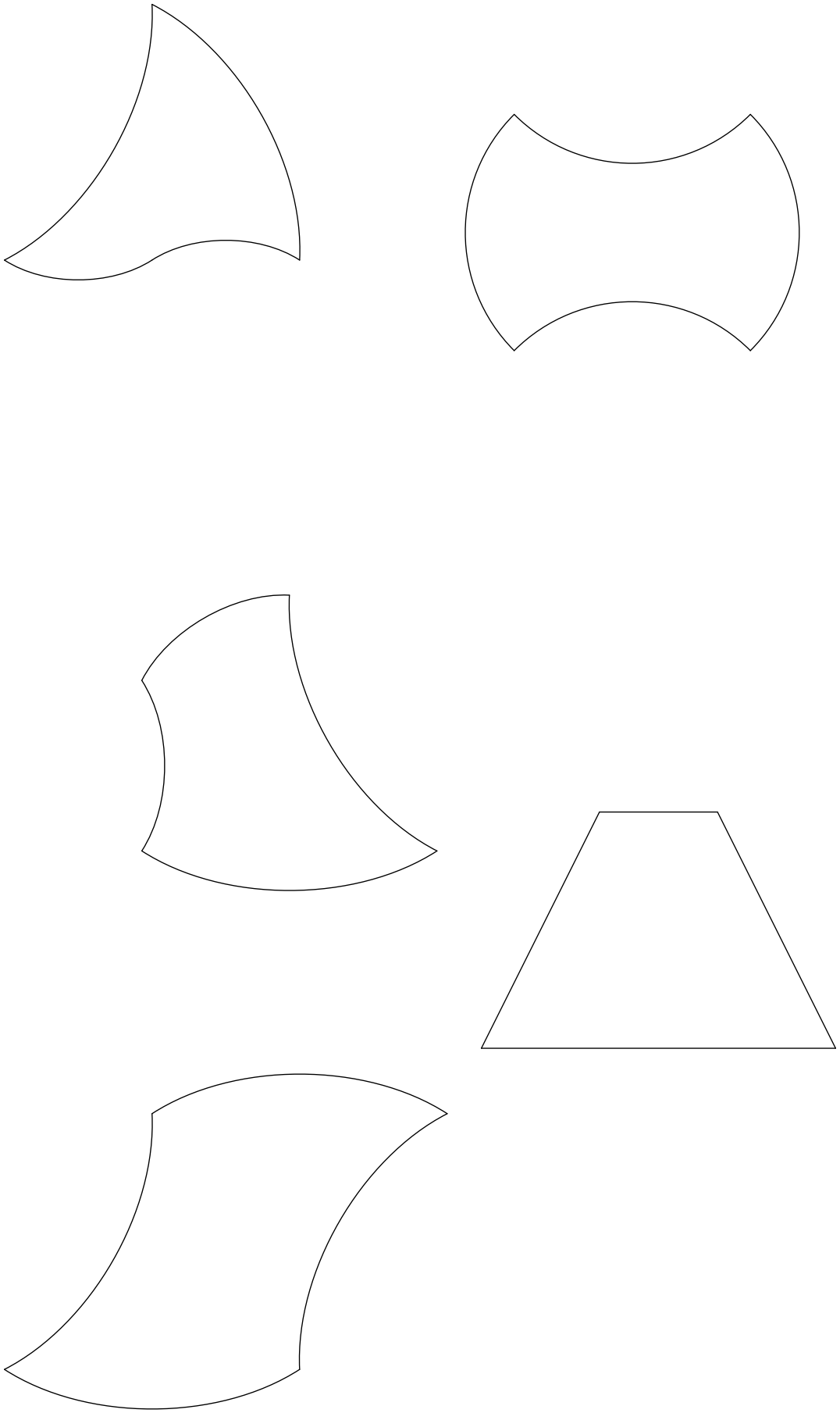

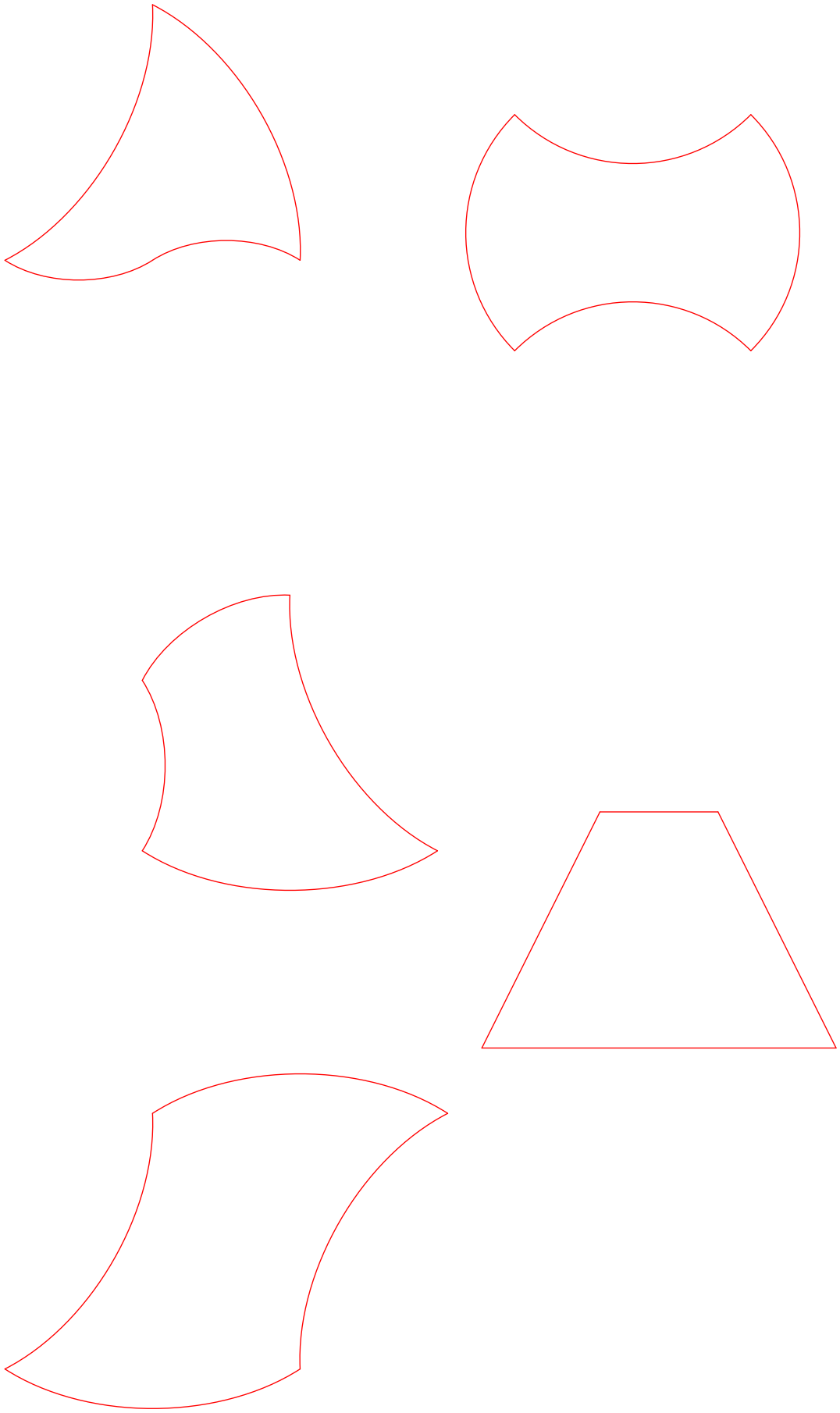

Se dan cinco baldosas que rellenan el plano. Deducir de que poligono regular o combinación de regulares salen.

Deducción geométrica de baldosas. 2008-2009

Se dan cinco baldosas que rellenan el plano. Deducir de que poligono regular o combinación de regulares salen.

Deducción geométrica de baldosas. 2008-2009