# 7

unidad didáctica

# LOS OFICIOS

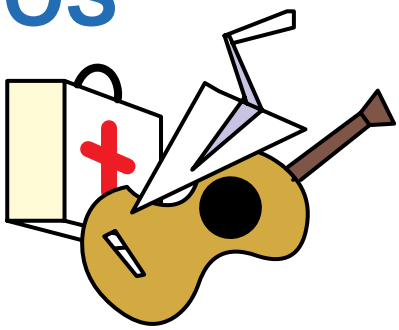

## Bloque 5

## Orientaciones metodológicas

**Orientaciones metodológicas de las actividades numeración, cálculo y resolución de problemas:**

**1.** Decena y unidad.
**2.** Discriminación de los números del 0 al 49.
**3.** Serie ascendente y descendente de 2 en 2, 3 en 3, de 5 en 5.
**4.** Dictado de números.
**5.** Identificación del anterior y posterior.
**6.** Ordenación de mayor a menor e inversa.
**7.** Símbolos > <.
**8.** Realización de sumas y restas con llevadas.
**9.** Ubicación correcta de operaciones en posición vertical.
**10.** Resolución de problemas sencillos de sumas.
**11.** Manejo de las horas: ….y ….. / ….menos …....
**12.** Unidad de medida: palmo, pie, cm y m.

# 20 veinte

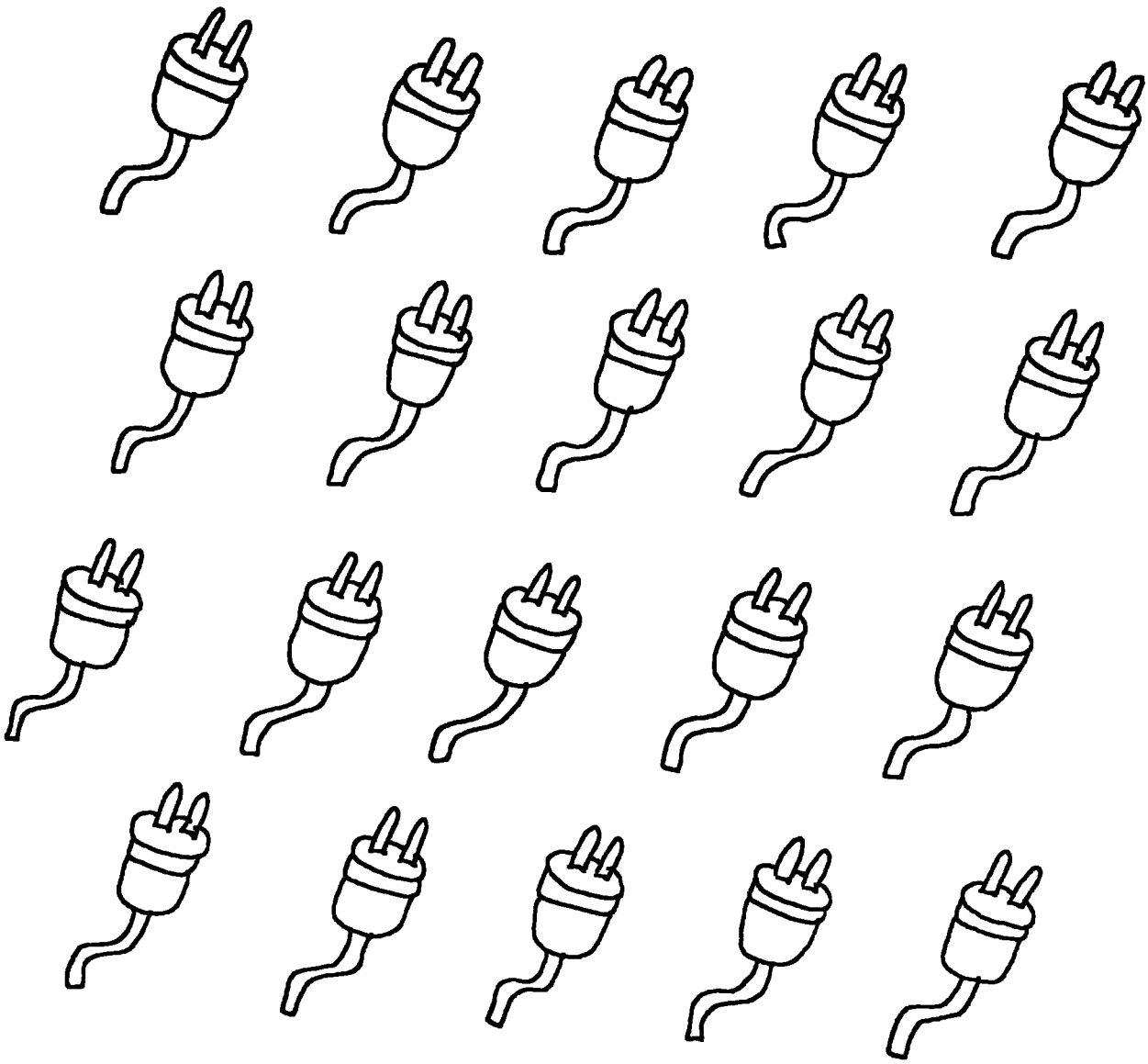

veinte

# 30 treinta

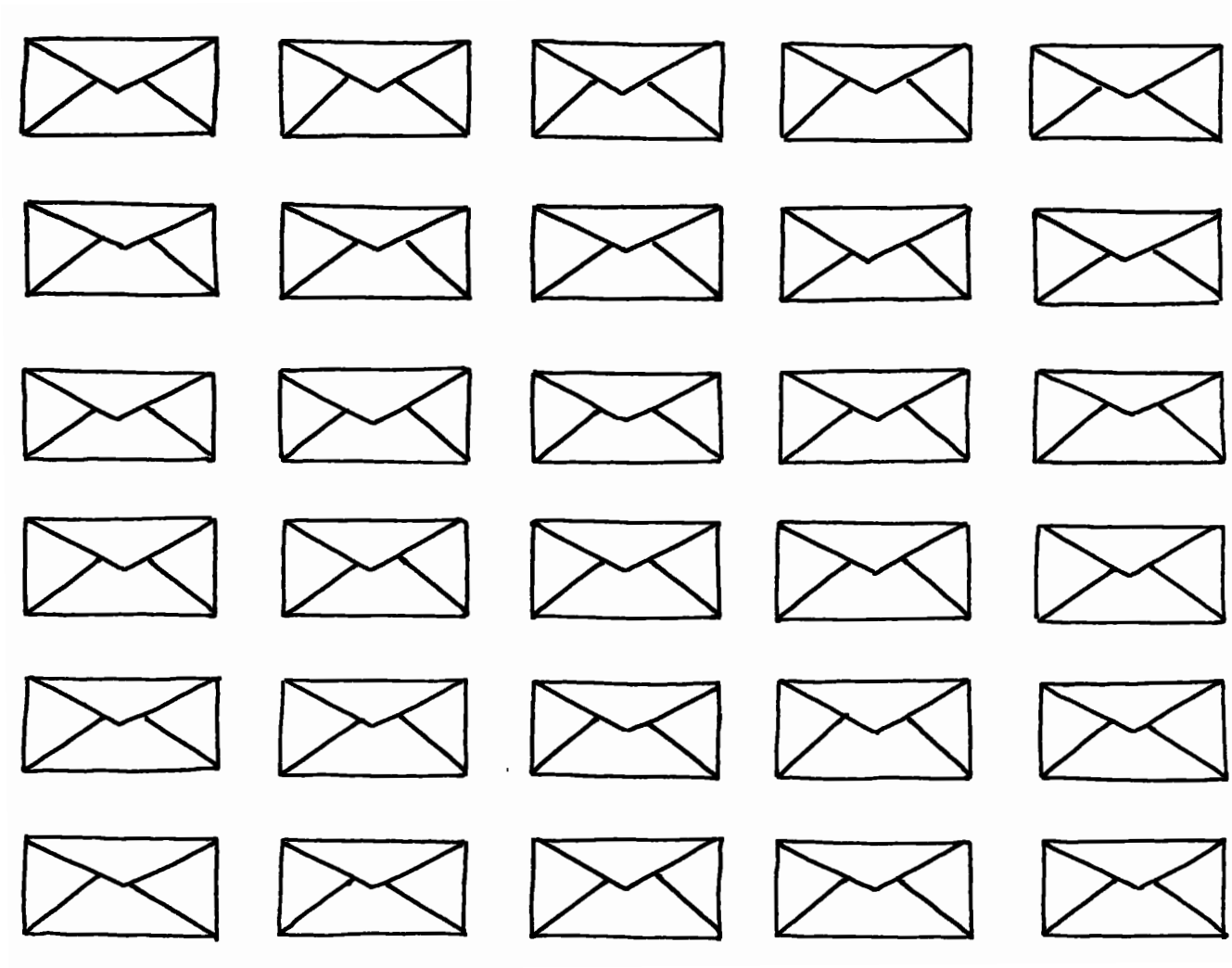

treinta

# 40 cuarenta

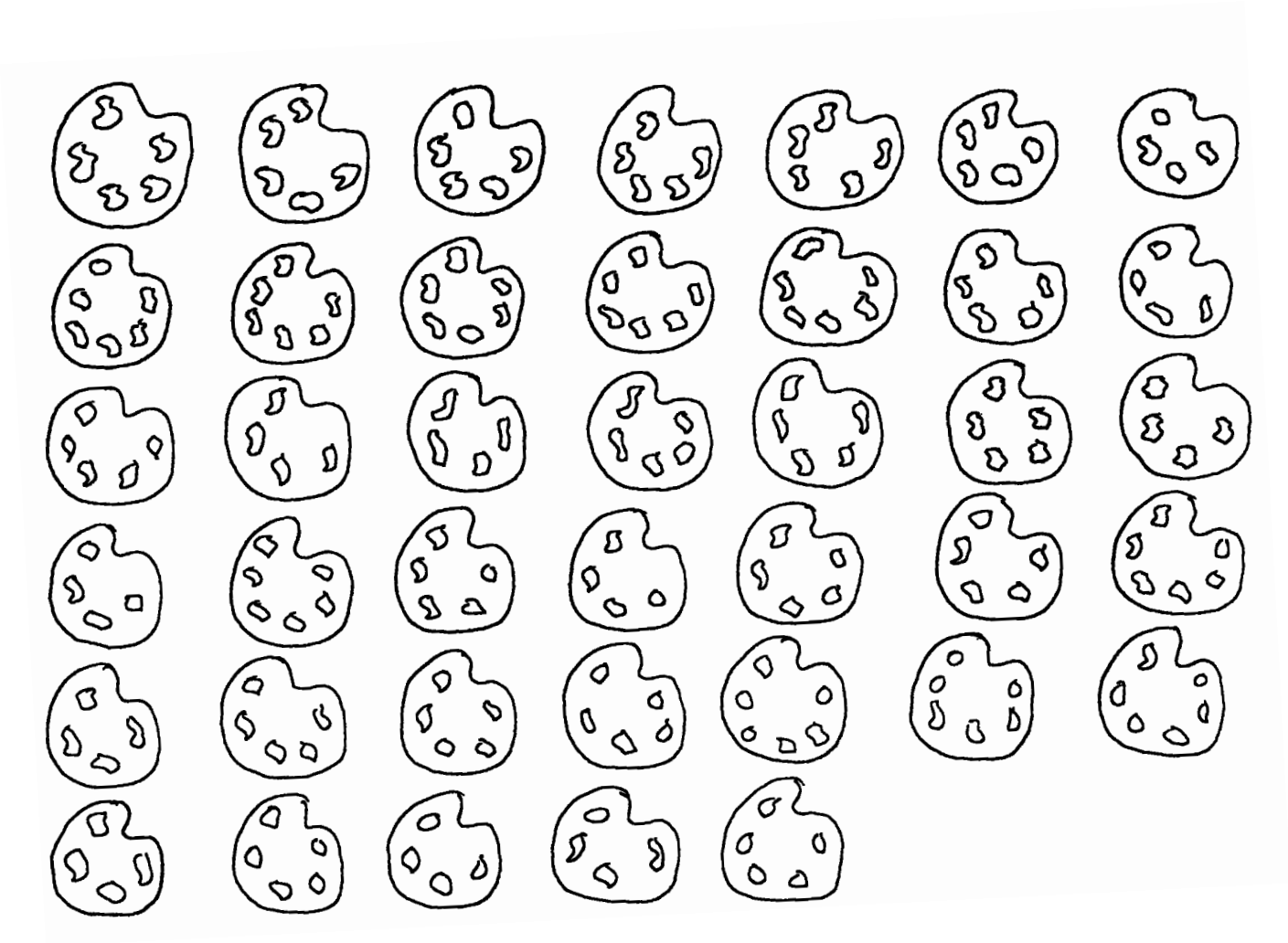

cuarenta

# Dictado de números.

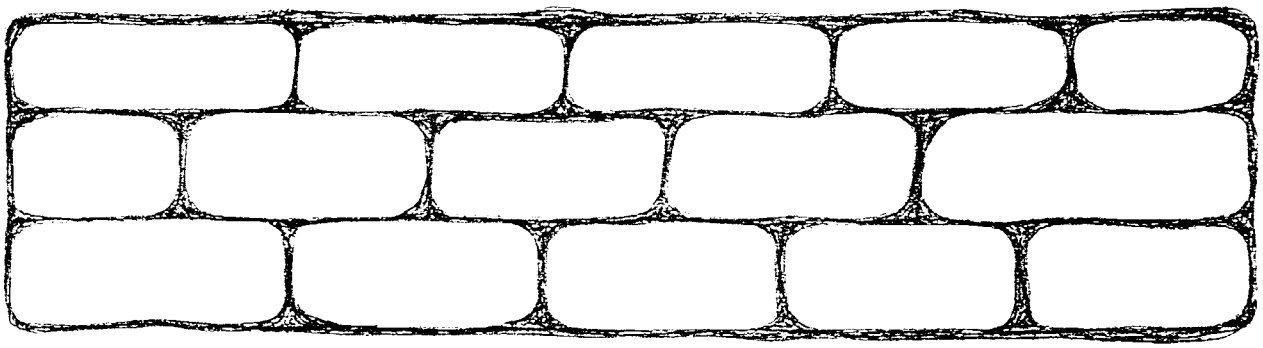

# Cuenta del 0 al 49

| | | | | | | | | | |
|---|---|---|---|---|---|---|---|---|---|
| 0 | | | | | | | | | |
| | | | | | | | | | |
| | | | | | | | | | |
| | | | | | | | | | |
| | | | | | | | | | |

Cuenta del 49 al 0.

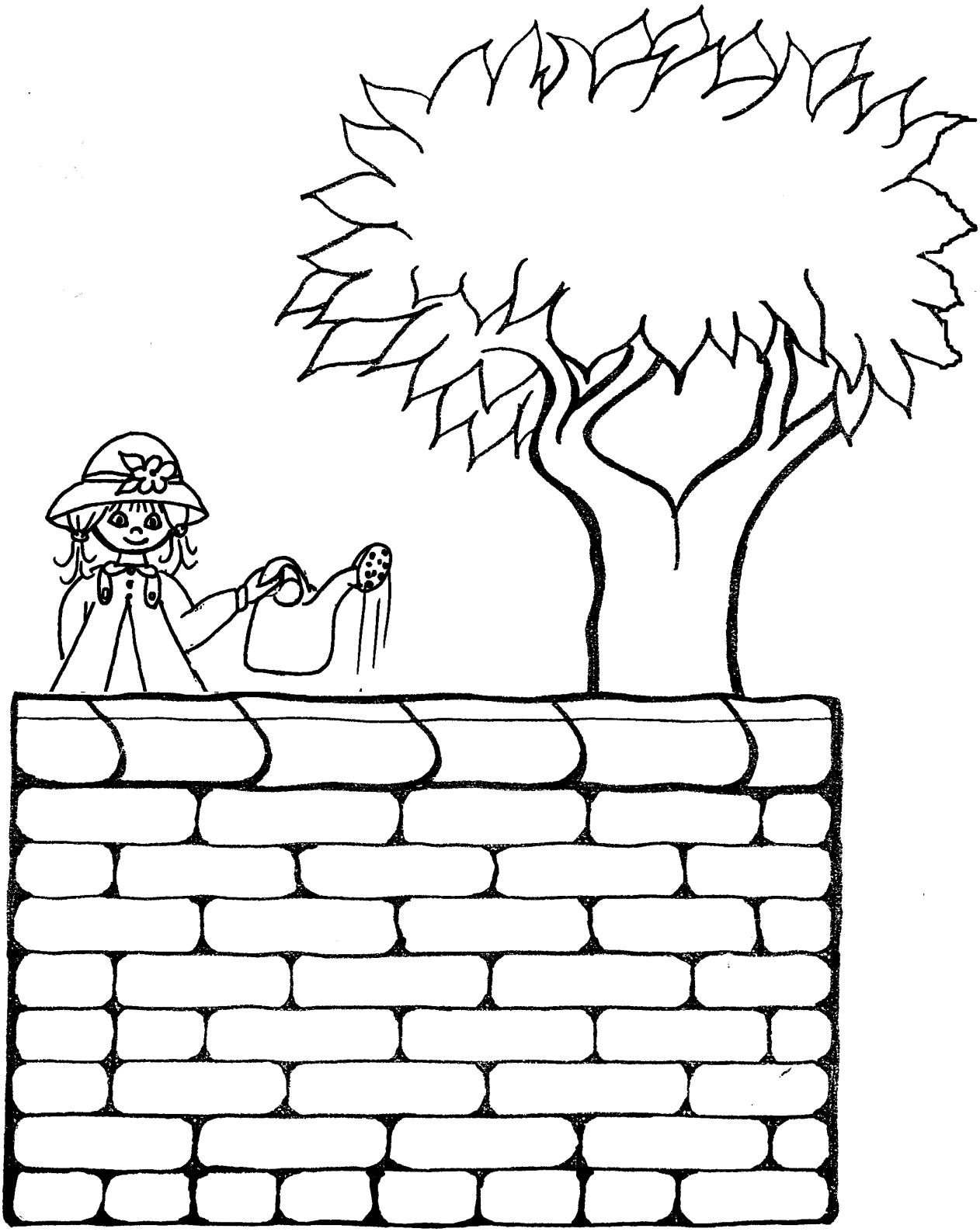

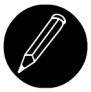

Une los puntos del 19 al 49

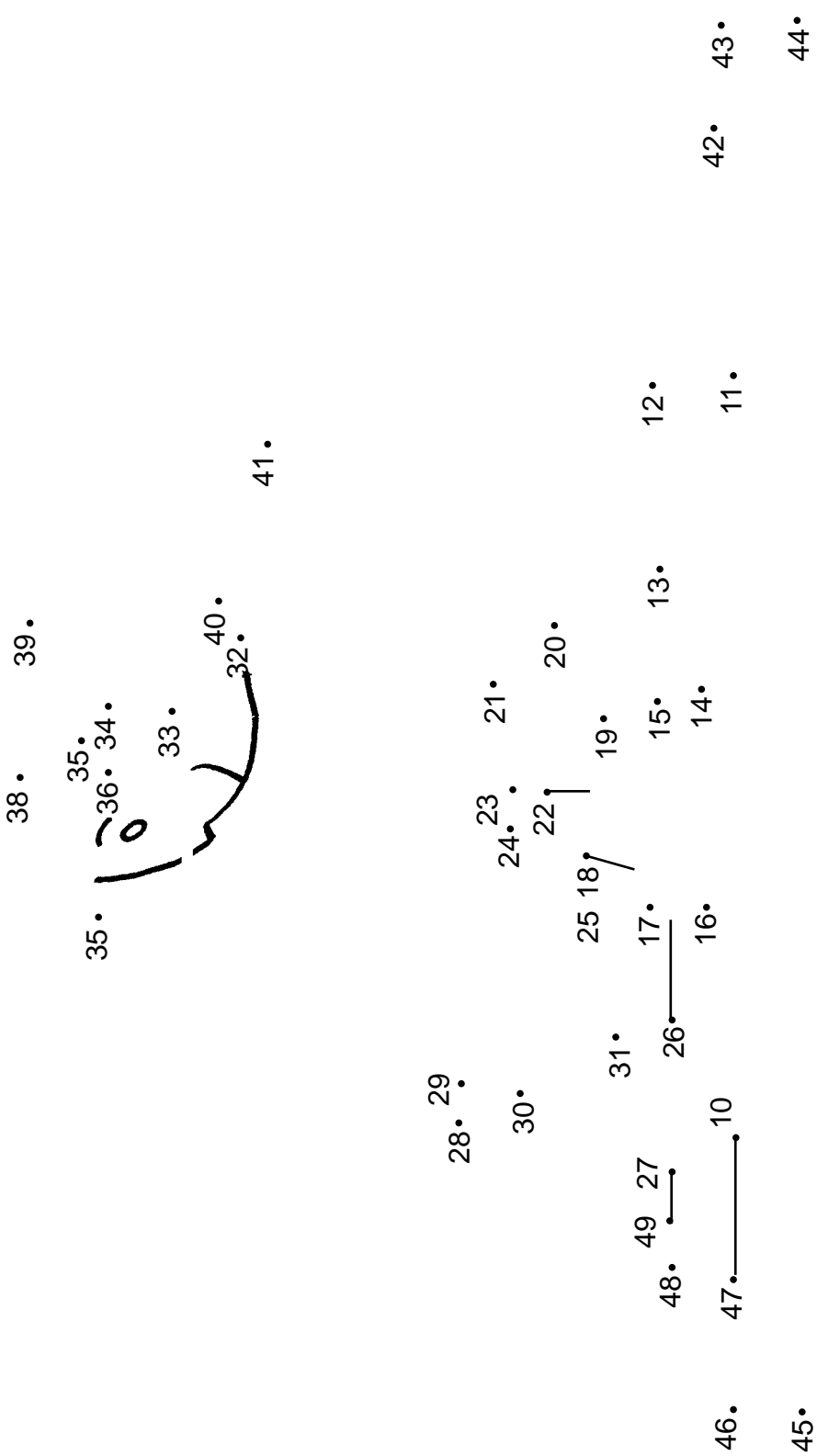


¿ Quién es ?

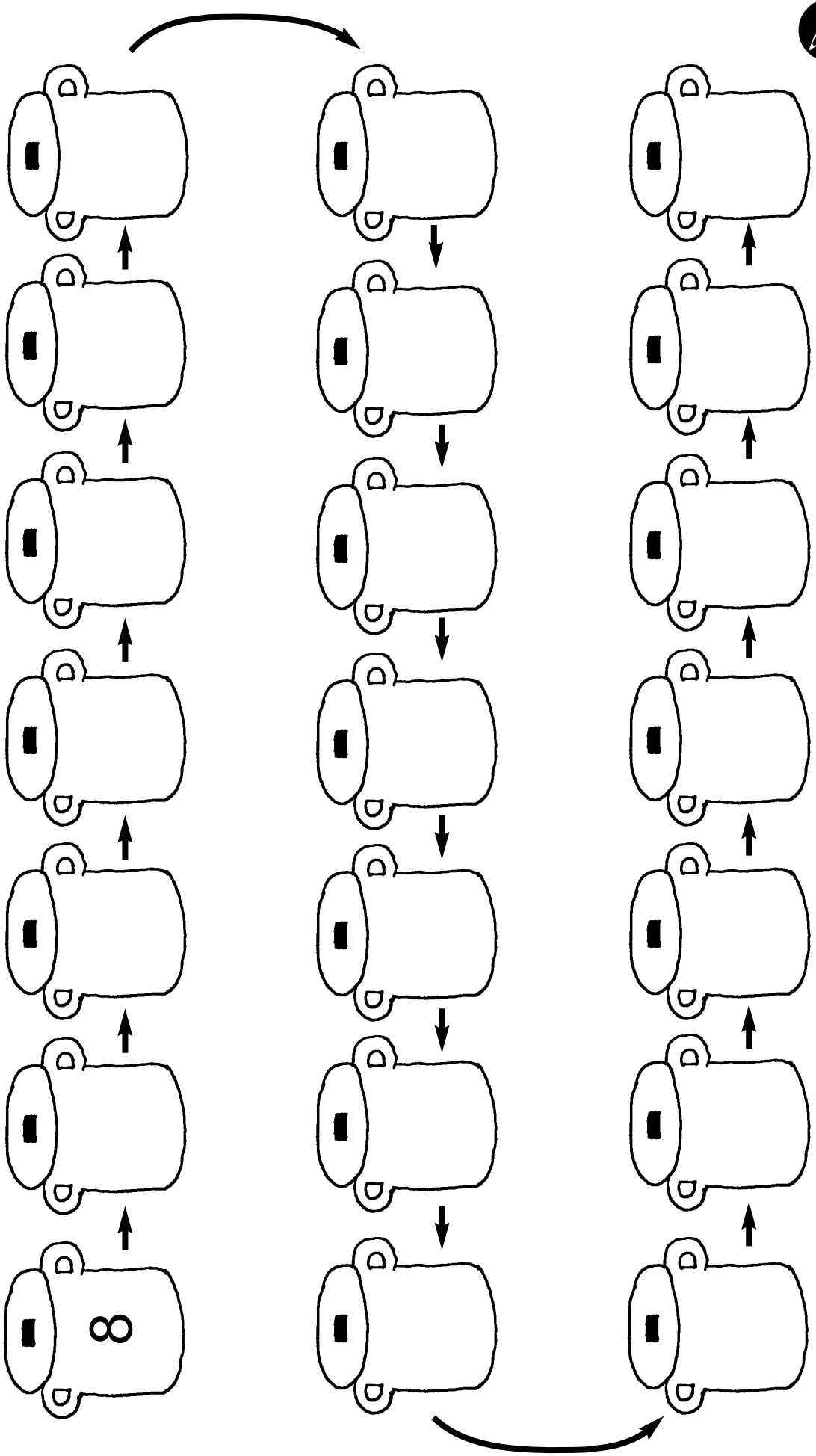

Cuenta de 2 en 2.

Continúa las series:

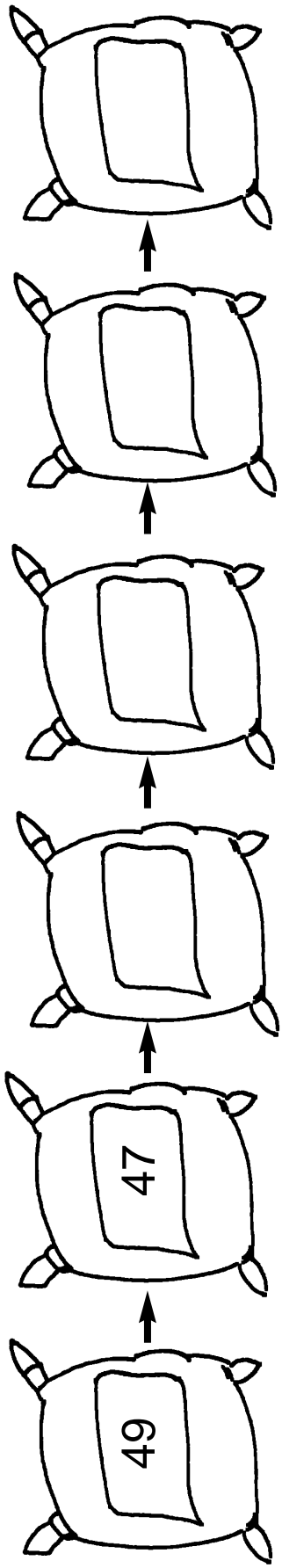


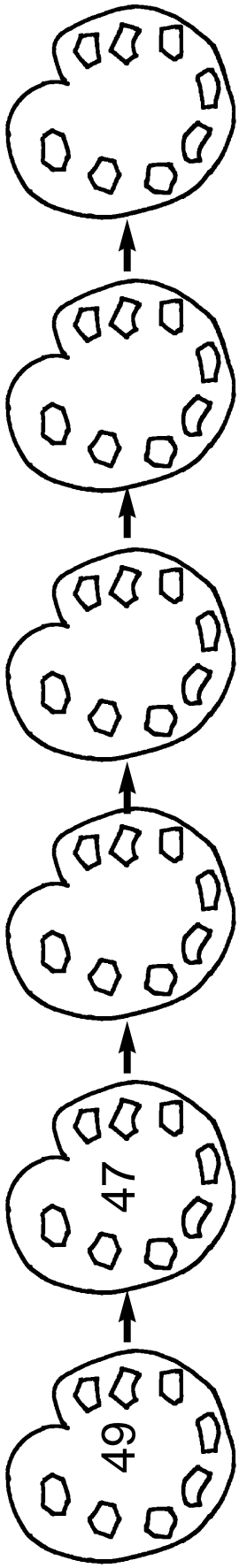


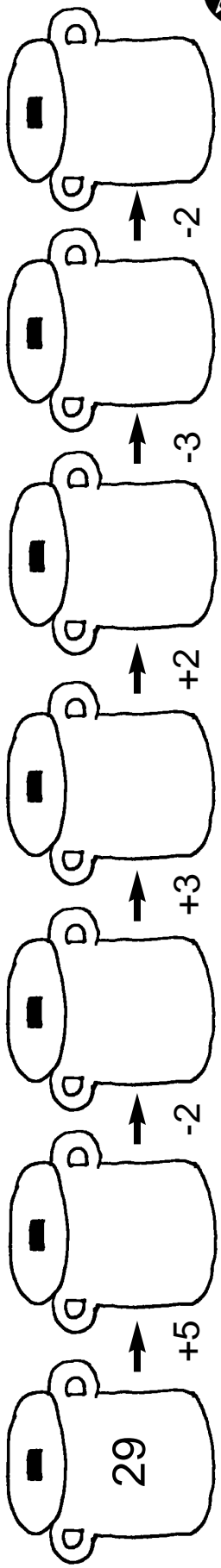

Cuenta de 3 en 3.

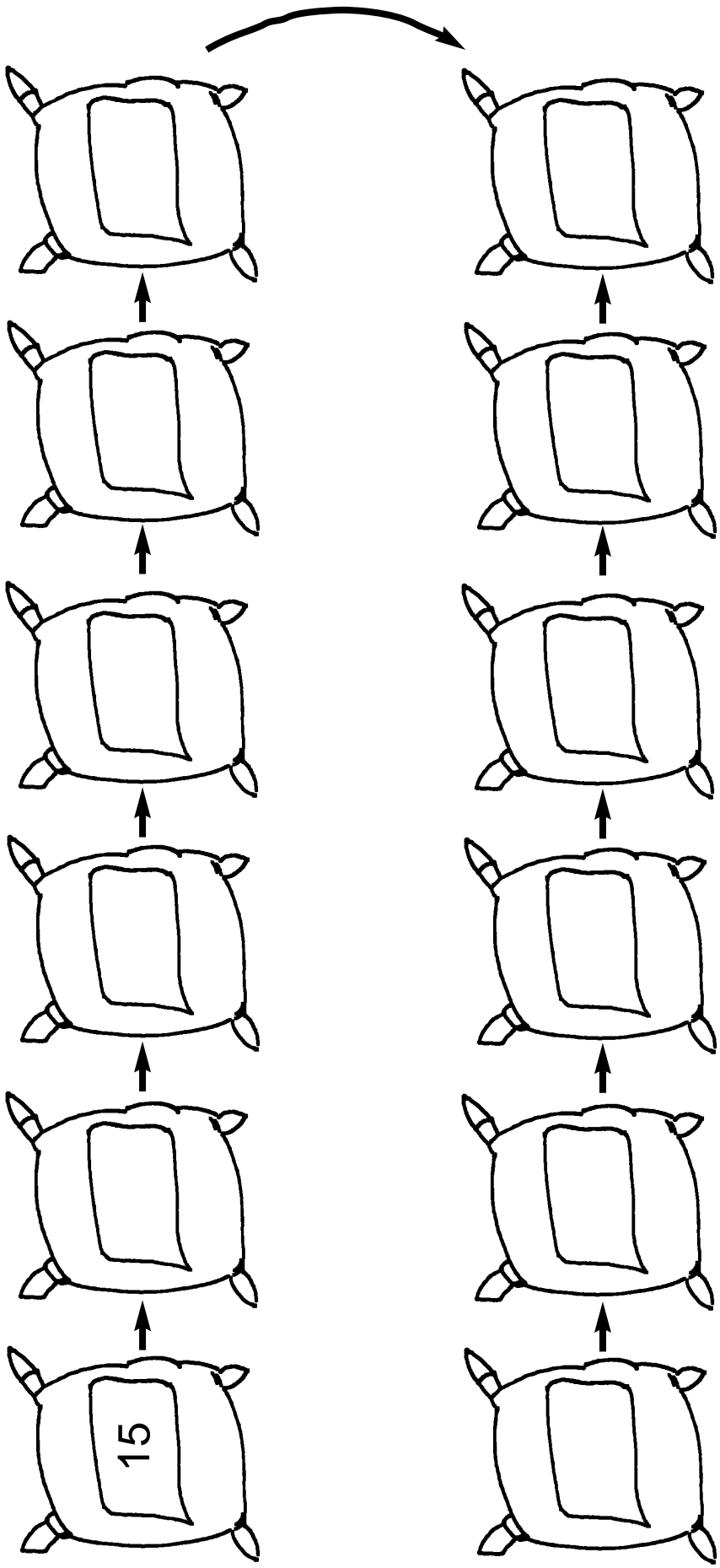

Continúa la series:

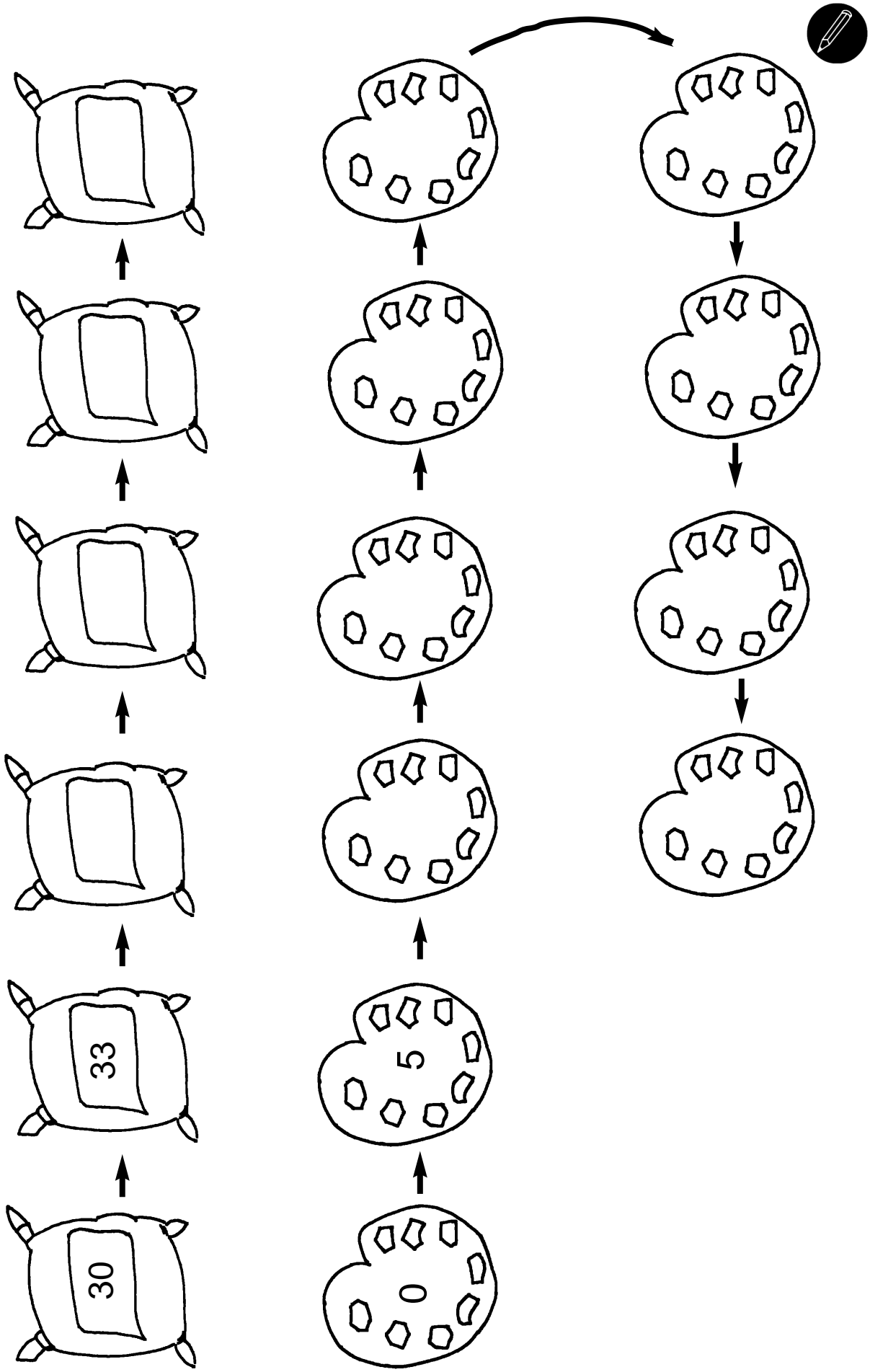

# Escribe el número anterior y posterior.

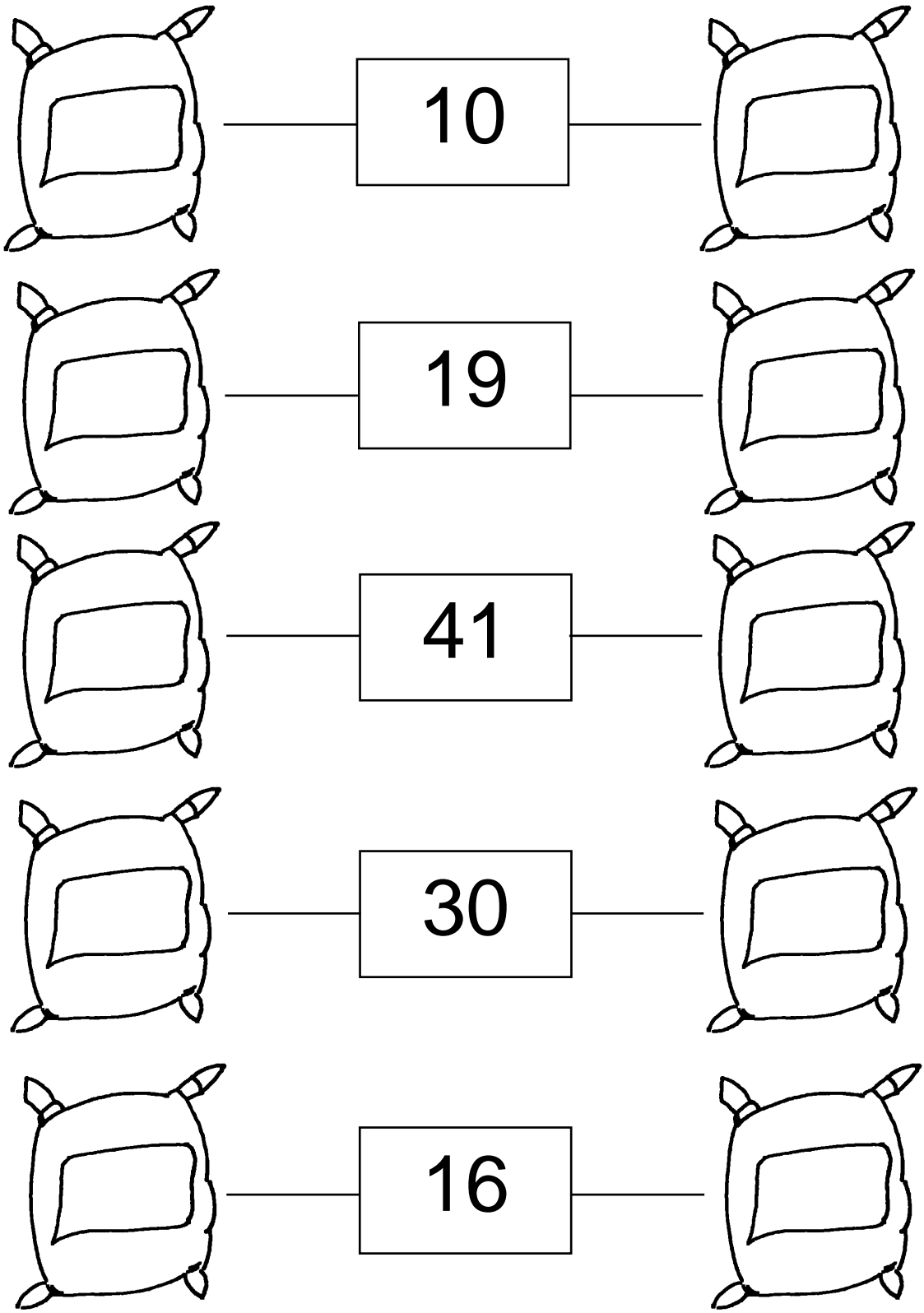

# Escribe el número anterior y posterior.

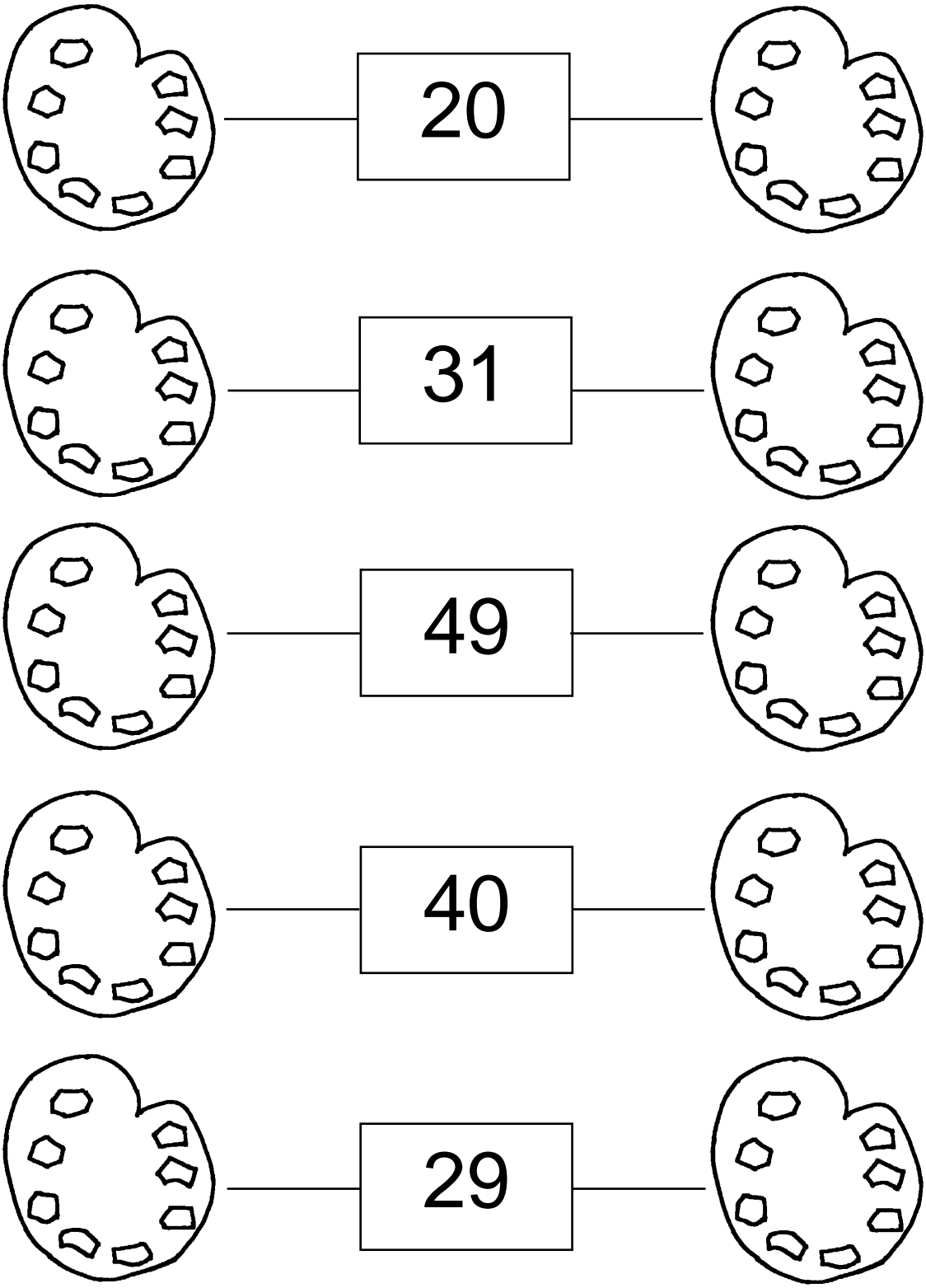

Rodea los números menores que:

| | |
|---|---|
| 40 | 2 - 17 - 49 - 36 - 42 - 29 - 50 |
| 30 | 36 - 45 - 21 - 10 - 32 - 50 - 16 |
| 47 | 29 - 48 - 36 - 28 - 50 - 11 |
| 39 | 46 - 38 - 25 - 49 - 16 - 9 |

Rodea los números mayores que:

| | |
|---|---|
| 20 | 17 - 41 - 28 - 50 - 36 - 20 |
| 38 | 45 - 39 - 22 - 6 - 18 - 49 - 20 |
| 10 | 8 - 29 - 42 - 6 - 50 - 34 |
| 40 | 29 - 50 - 36 - 42 - 27 - 45 |

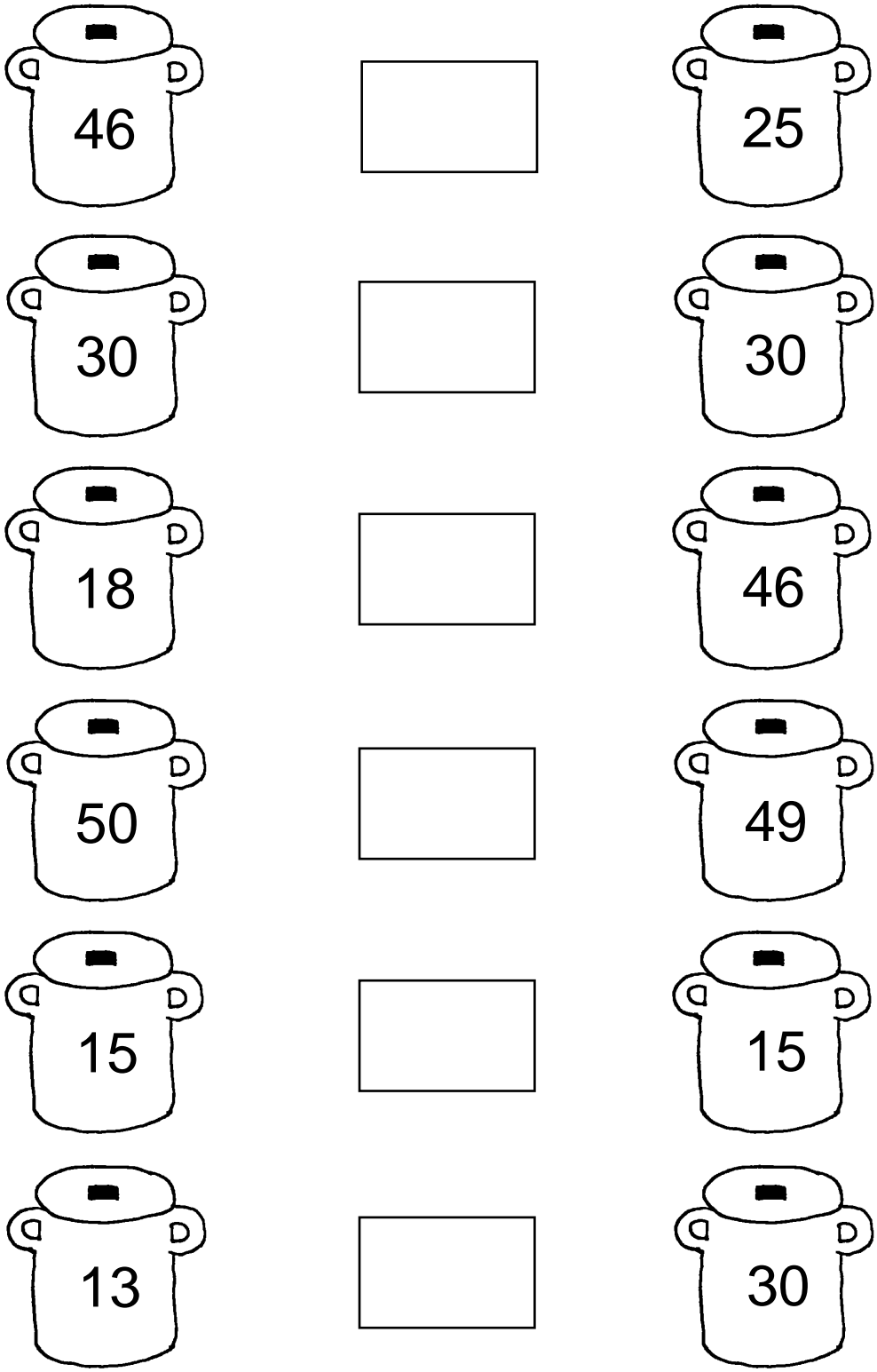

Pon el signo que corresponda: mayor que (>), menor que (<) o igual a (=).

## Coloca y suma.

29+6 | 7+14 | 26+20

14+18 | 19+26 | 17+8

6+34 | 18+14 | 36+8

## Coloca y resta.

38-4 | 45-31 | 36-24

28-5 | 49-36 | 28-16

34-32 | 45-3 | 49-19

Suma:

| | | | | | |
|---|---|---|---|---|---|
| + 13<br>9 | + 24<br>16 | + 31<br>9 | + 15<br>19 | + 8<br>28 | + 36<br>6 |
| + 32<br>8 | + 19<br>24 | + 7<br>38 | + 12<br>39 | + 28<br>19 | + 21<br>19 |
| + 18<br>18 | + 17<br>27 | + 36<br>9 | + 5<br>29 | + 18<br>16 | + 14<br>29 |

Suma:

| | | | | | |
|---|---|---|---|---|---|
| 49 - 15 = | 48 - 24 = | 47 - 35 = | 46 - 43 = | 45 - 13 = | 44 - 23 = |
| 43 - 32 = | 42 - 12 = | 41 - 21 = | 40 - 10 = | 39 - 27 = | 38 - 32 = |
| 37 - 14 = | 36 - 25 = | 35 - 31 = | 34 - 23 = | 33 - 12 = | 32 - 2 = |

# Resolución de problemas.

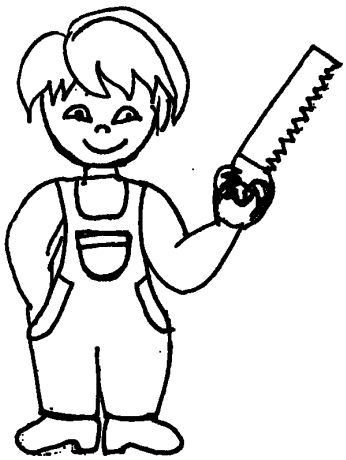

Un carpintero tiene 19 chinchetas y el otro 22.

¿Cuántas chinchetas tienen entre los dos?

Operación:

Solución:

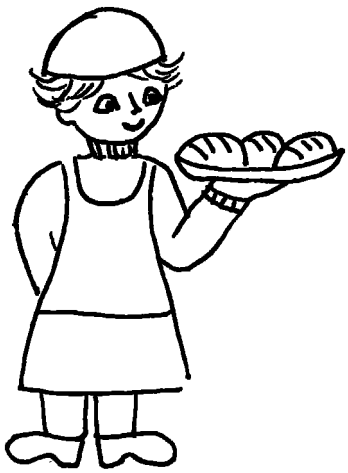

En la panadería han vendido 46 bollos, y en la pastelería 35. ¿Cuántos bollos más han vendido en la panadería que en la pastelería?

Operación:

Solución:

# Resolución de problemas.

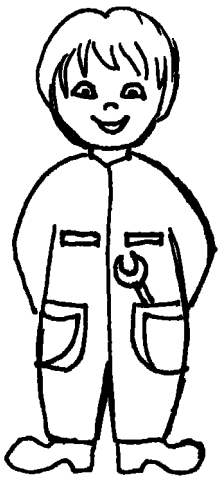

Un mecánico tiene 46 coches para revisar y ya ha revisado 13 ¿Cuántos coches le faltan por revisar?

Operación:

Solución:

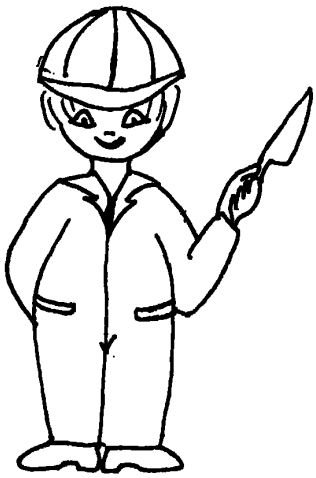

Pepe ha colocado 19 azulejos del cuarto de baño y Antonio 8 azulejos. ¿Cuántos azulejos ha colocado menos Antonio que Pepe?

Operación:

Solución:

# Dibuja la hora que es.

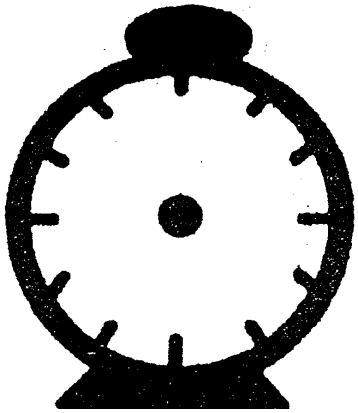

Las siete menos veinticinco

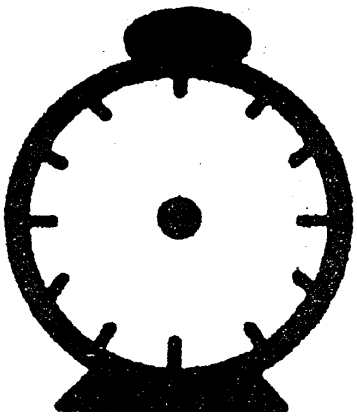

Las seis y diez

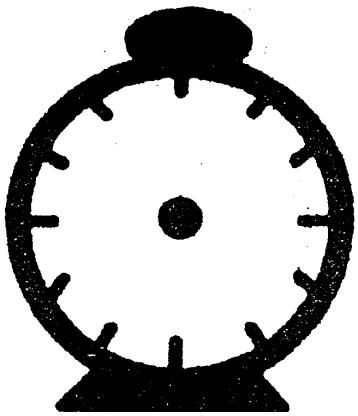

Las tres menos veinte

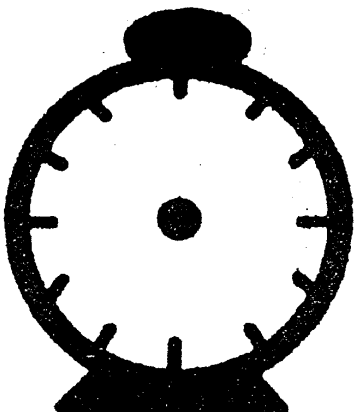

Las cinco y cinco

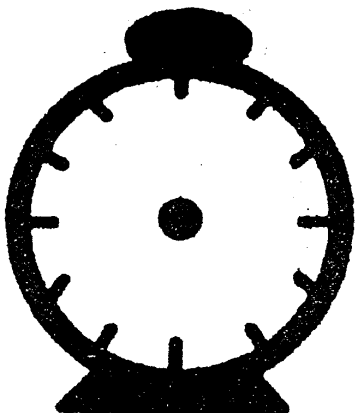

Las ocho menos cinco

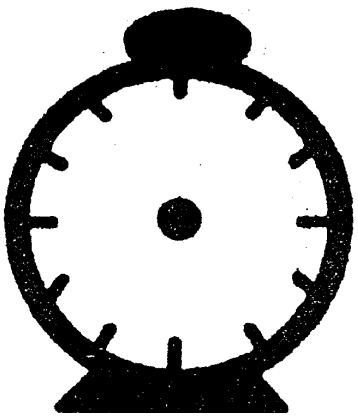

Las nueve y veinte

# Escribe la hora que es.

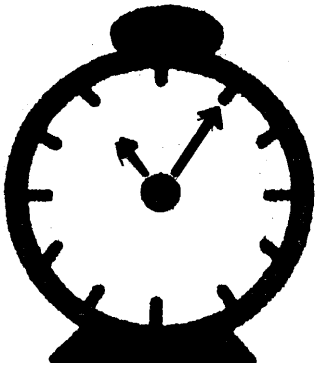

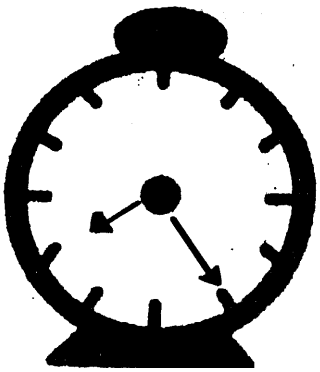

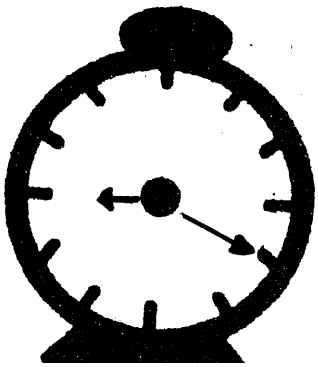

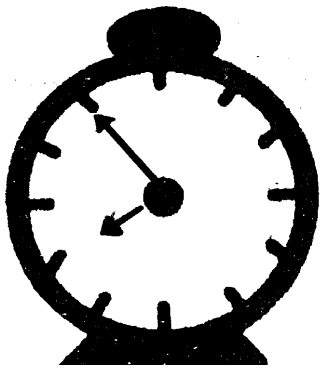

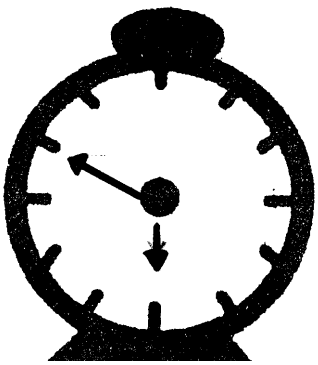

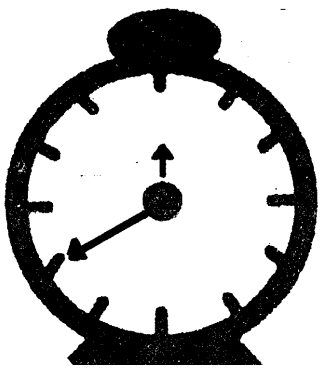

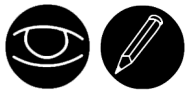

Escribe la hora.

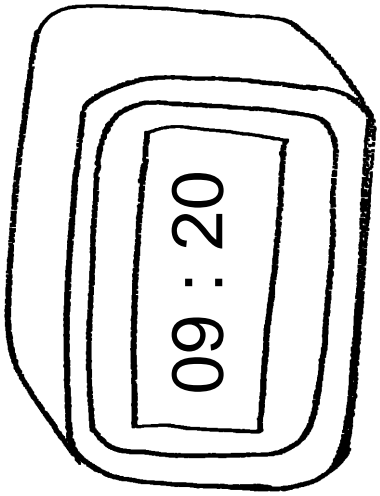


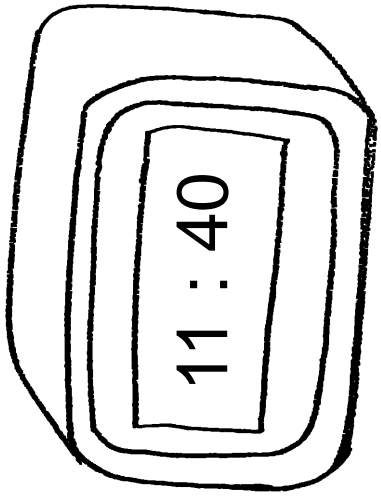


Dibuja la hora.

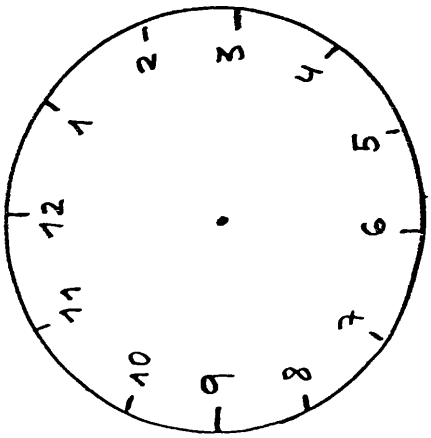

Las ocho menos diez

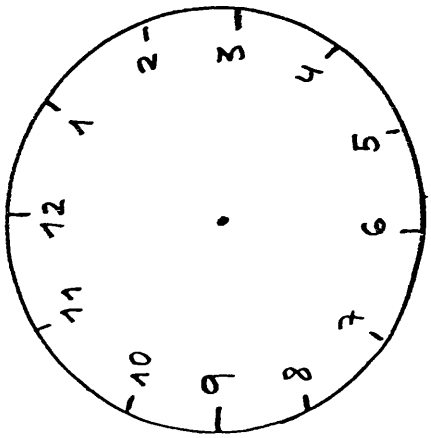

Las tres y veinte

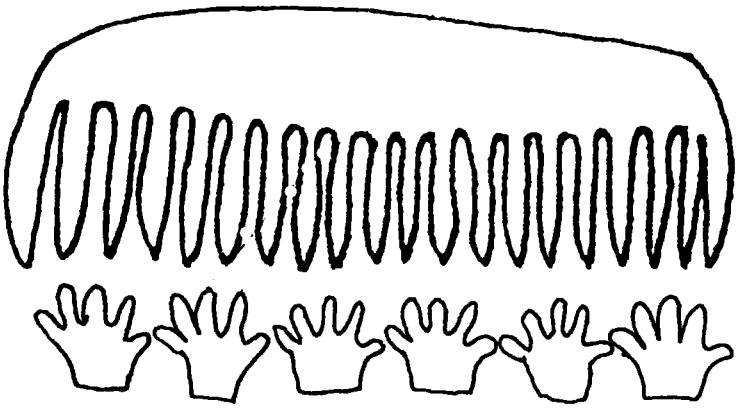

El peine mide ☐ palmos

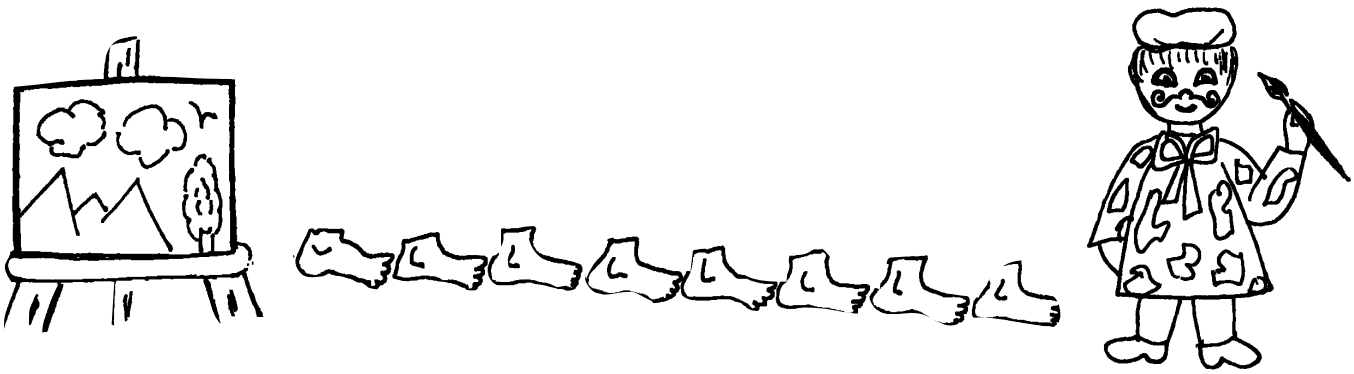

*La mesa mide ☐ palmos de largo y ☐ de ancho.

La distancia entre el cuadro y el pintor es de ☐ pies

*La clase mide ☐ pies de largo y ☐ de ancho.

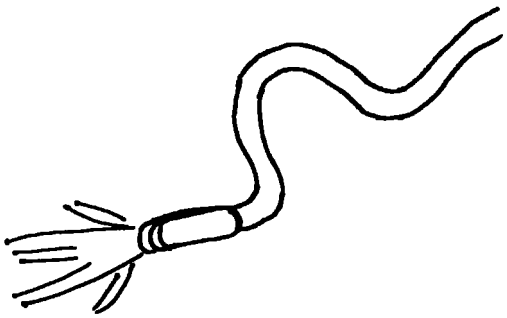

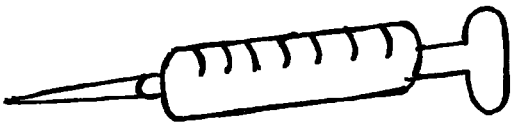

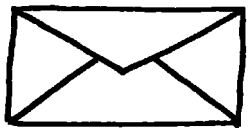

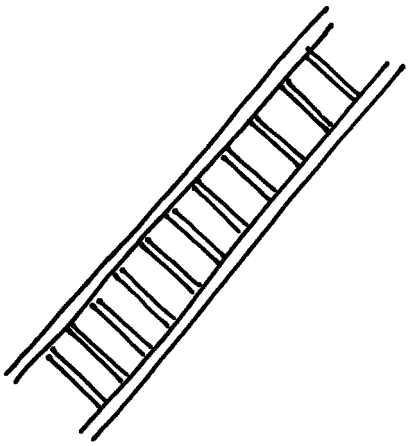

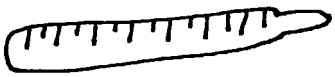

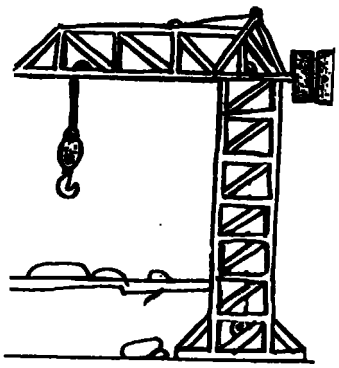

Rodea en rojo los objetos que se miden en cm y en azul los que se miden en m

Mide con tu regla:

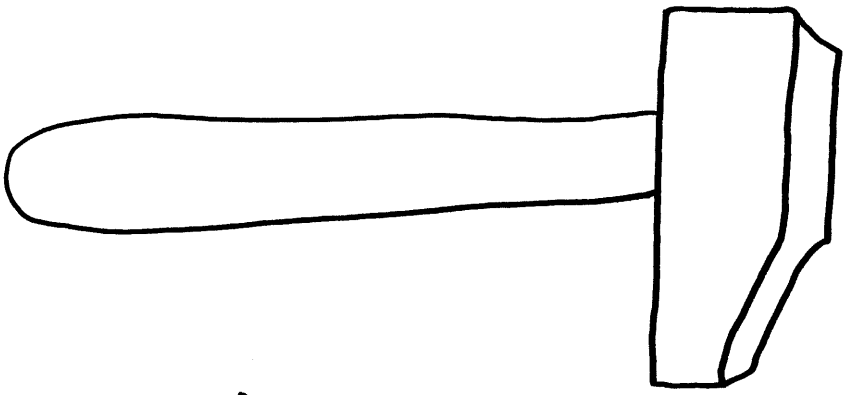

El martillo mide ☐ centímetros

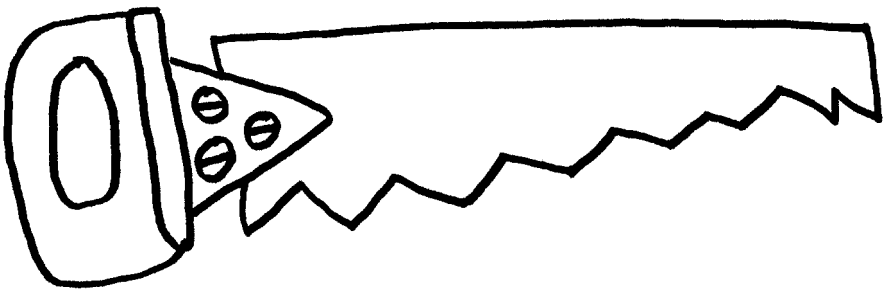

El sierra mide ☐ centímetros

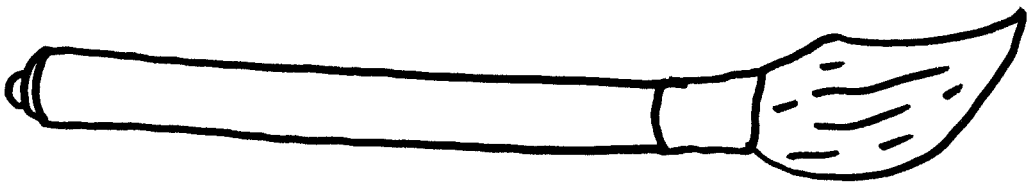

El pincel mide ☐ centímetros